Explore relationships between similar shapes

1 Work out the missing lengths in these pairs of similar shapes.

a)

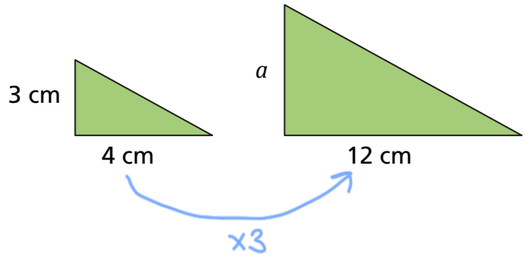

a = 9 cm

b)

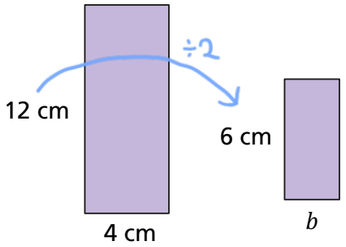

b = 2 cm

c)

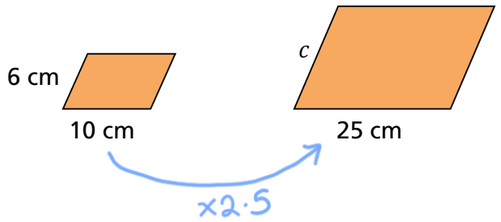

c = 15cm

d)

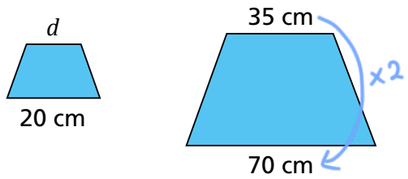

d = 10cm

2

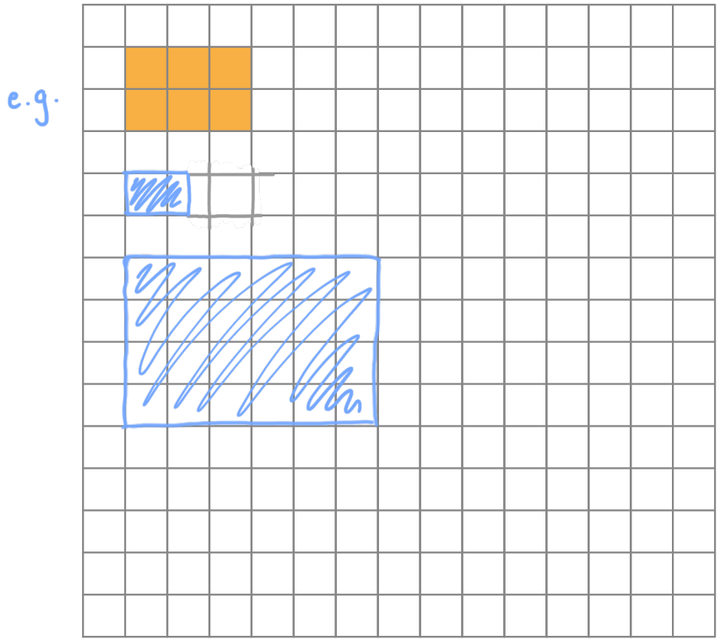

Draw two similar rectangles on the grid.

3

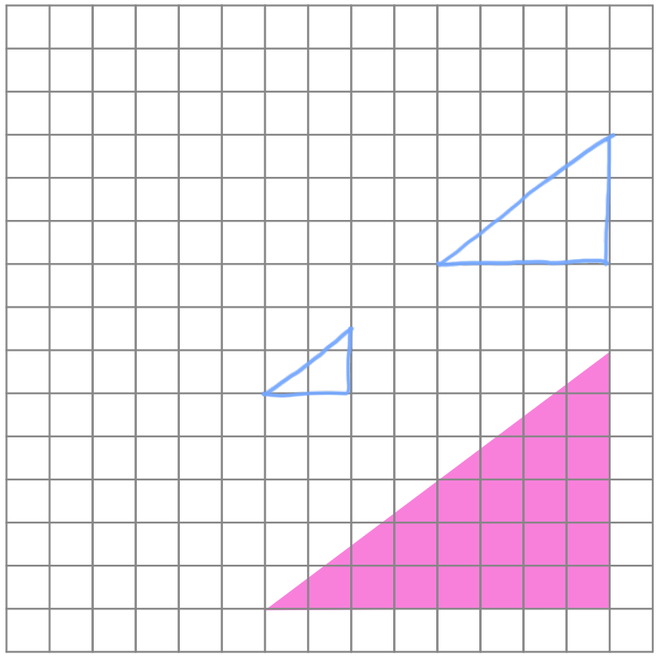

Draw two similar triangles on the grid.

© White Rose Maths 2019

4

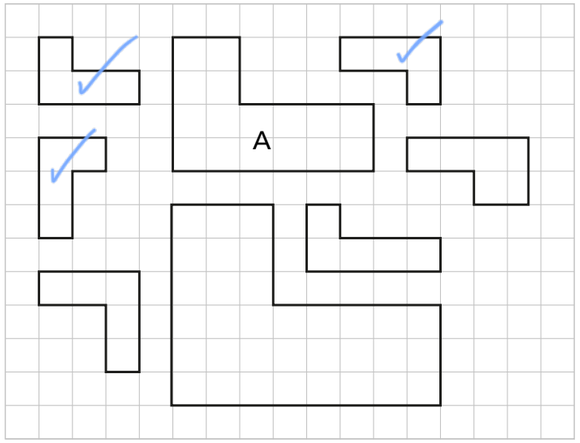

Which of these shapes are similar to shape A? Tick your answers.

5

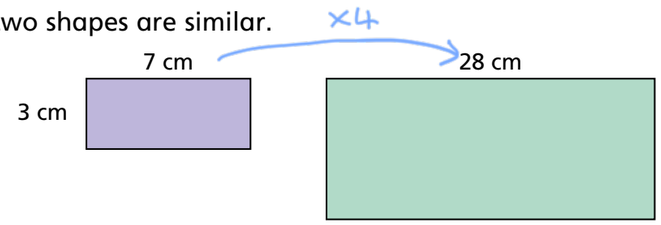

These two shapes are similar.

a) Work out the perimeter of the smaller rectangle.

3 + 7 + 3 + 7 = 20

20cm

b) Work out the perimeter of the larger rectangle.

80cm

c) What do you notice about your answers in part a) and part b)?
Discuss it with a partner.

6

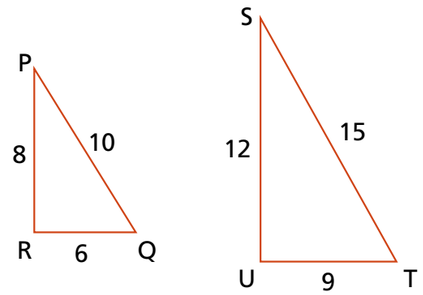

a) Work out the ratios, giving your answers in the simplest form.

PR : SU $\boxed{2}$: $\boxed{3}$ 8 : 12

RQ : UT $\boxed{2}$: $\boxed{3}$ 6 : 9

PQ : ST $\boxed{2}$: $\boxed{3}$ 10 : 15

b) What do you notice about your answers?

c) Work out the ratios, giving your answers in the simplest form.

PR : RQ $\boxed{4}$: $\boxed{3}$ 8 : 6

SU : UT $\boxed{4}$: $\boxed{3}$ 12 : 9

d)

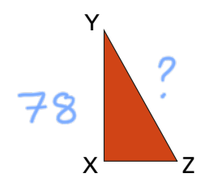

Triangle XYZ is similar to triangle PRQ

XY = 78

Find the value of YZ.

78 ÷ 8 = 9.75

9.75 × 10 = 97.5

© White Rose Maths 2019